One

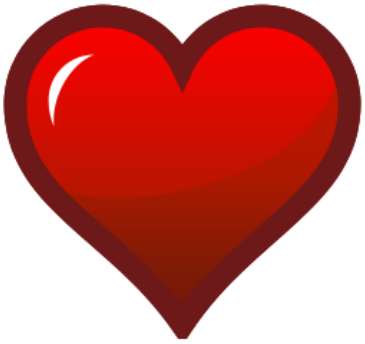

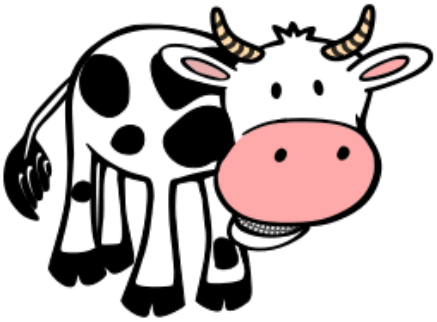

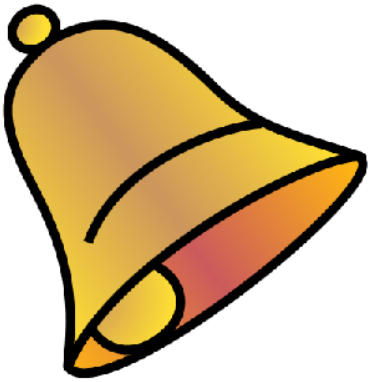

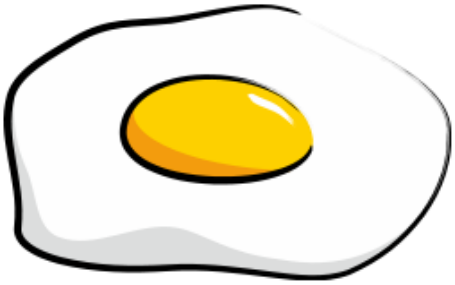

Parents, ask your child to:

- Trace the numbers
- Count how many objects are in each group and write the answer in the box

1 1 1 1 1

guruparents.com

Two

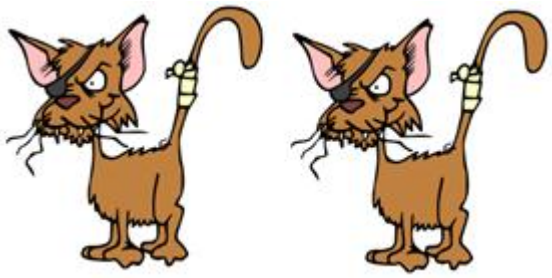

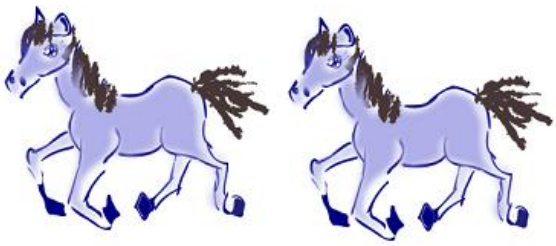

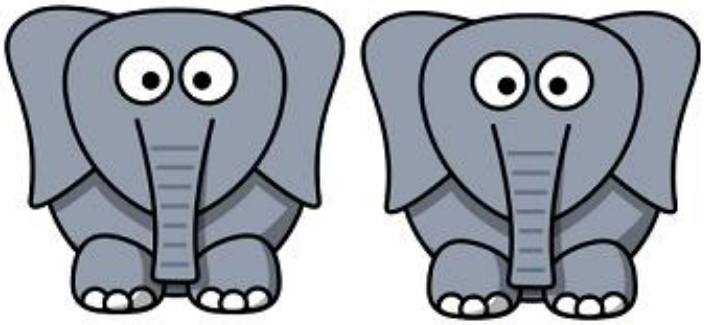

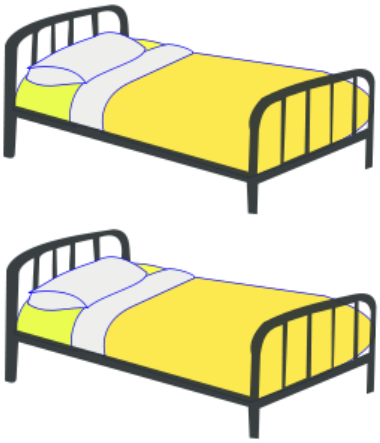

Parents, ask your child to:

- Trace the numbers
- Count how many objects are in each group and write the answer in the box

2 2 2 2 2

guruparents.com

Three

Parents, ask your child to:

- Trace the numbers
- Count how many objects are in each group and write the answer in the box

3 3 3 3 3

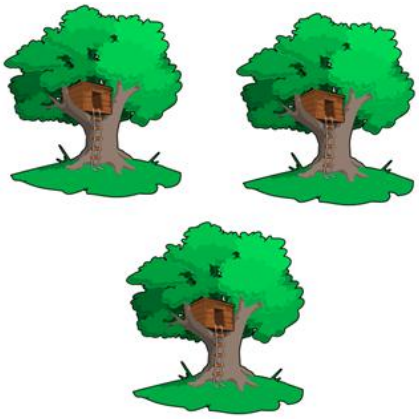

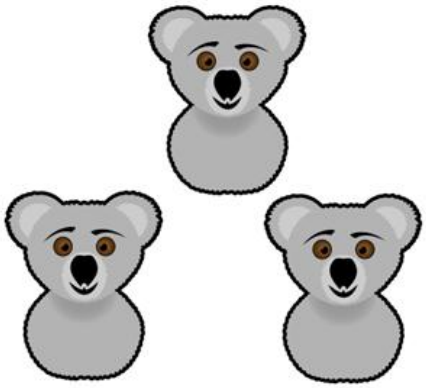

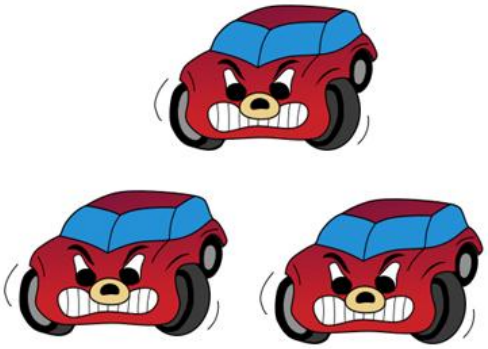

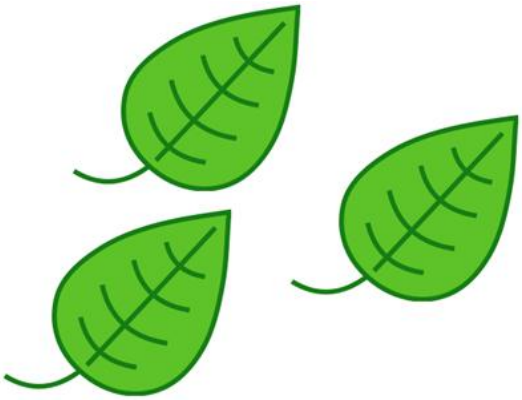

guruparents.com

Four

Parents, ask your child to:

- Trace the numbers
- Count how many objects are in each group and write the answer in the box

4 4 4 4 4

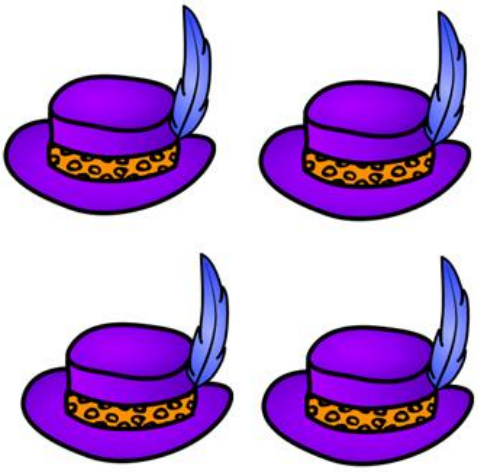

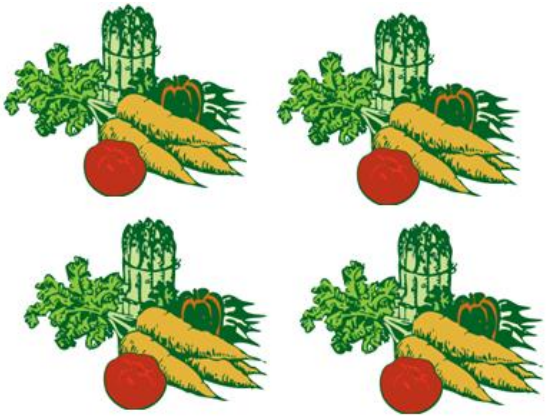

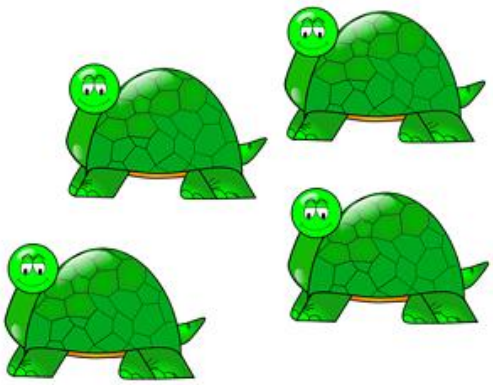

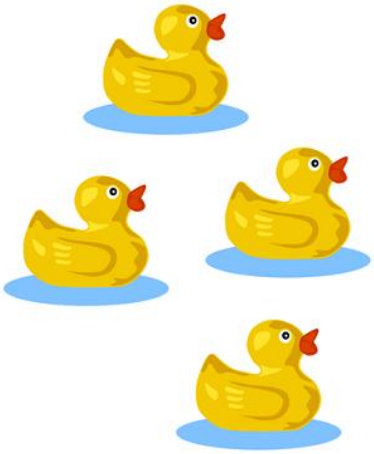

guruparents.com

Five

Parents, ask your child to:

- Trace the numbers
- Count how many objects are in each group and write the answer in the box

5 5 5 5 5

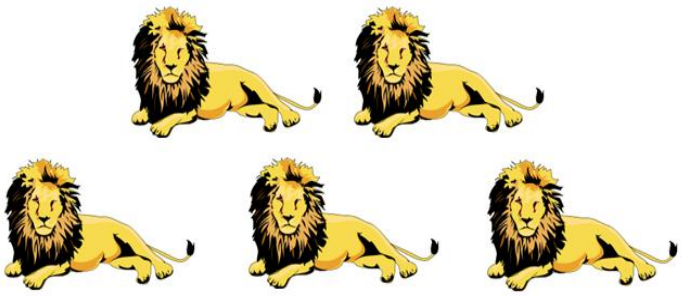

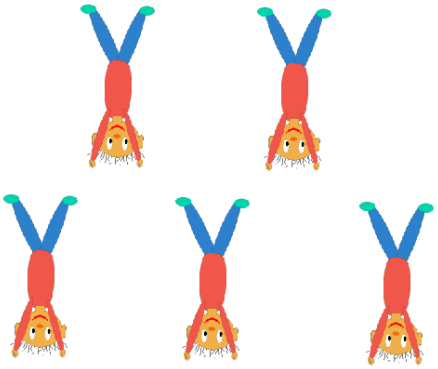

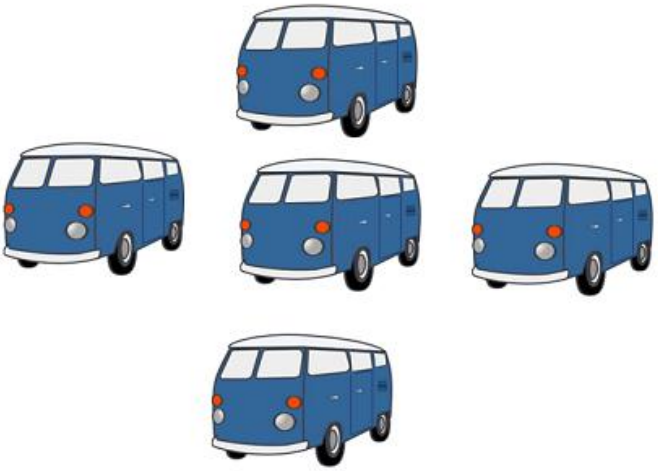

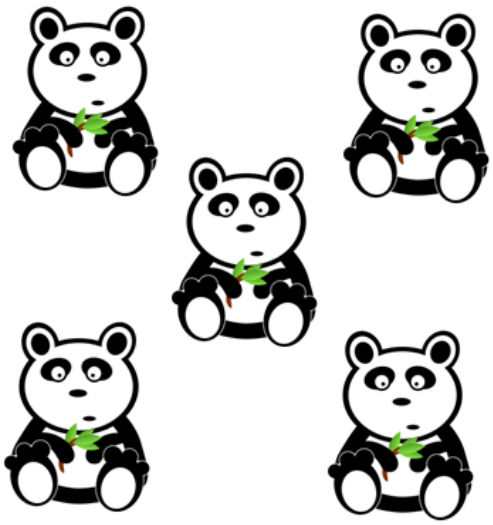

guruparents.com

Six

Parents, ask your child to:

- Trace the numbers
- Count how many objects are in each group and write the answer in the box

6 6 6 6 6

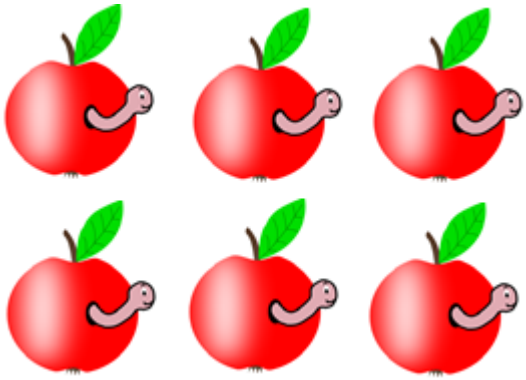

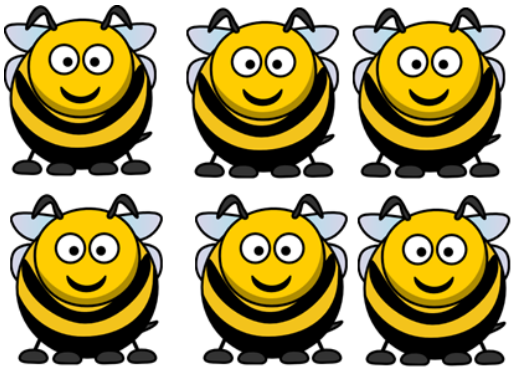

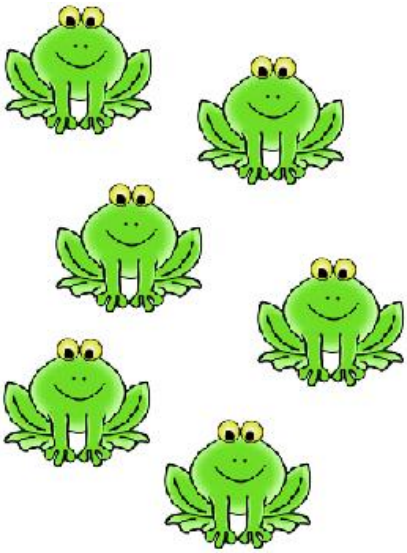

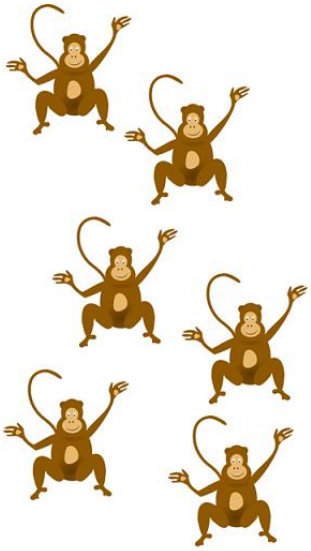

guruparents.com

Seven

Parents, ask your child to:

- Trace the numbers

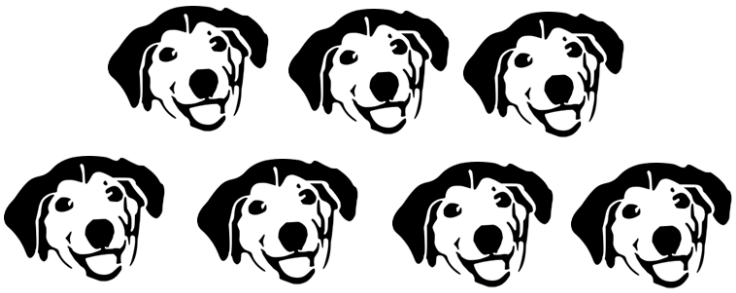

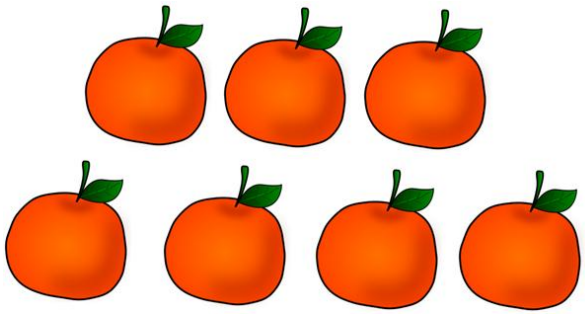

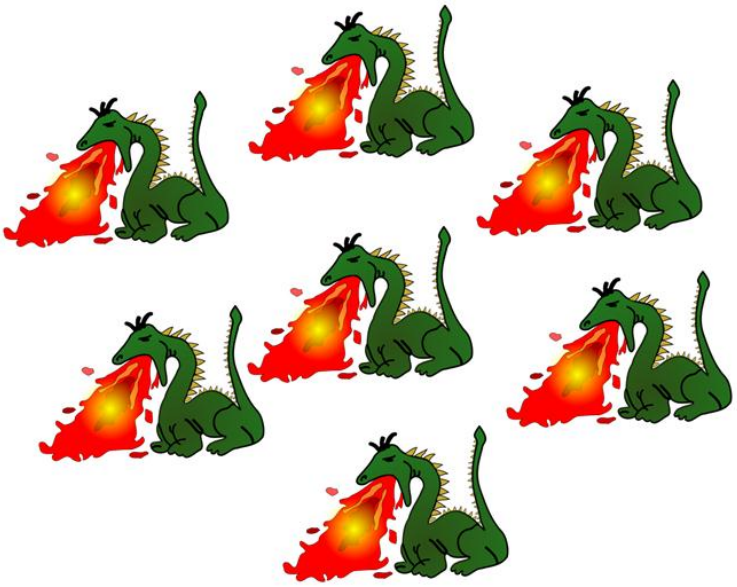

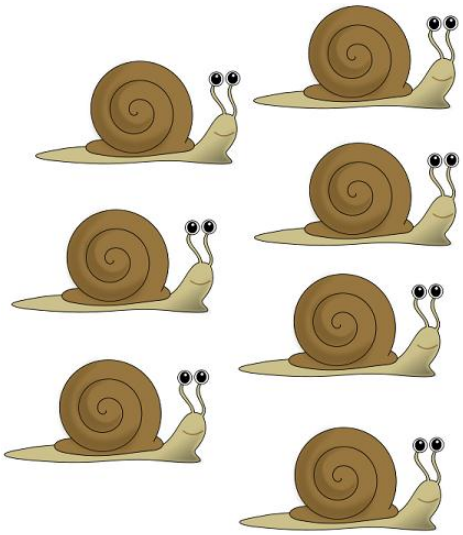

- Count how many objects are in each group and write the answer in the box

7 7 7 7 7

guruparents.com

Eight

Parents, ask your child to:

- Trace the numbers

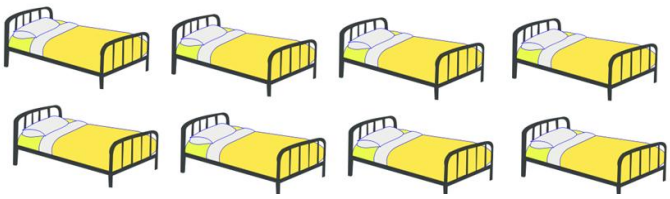

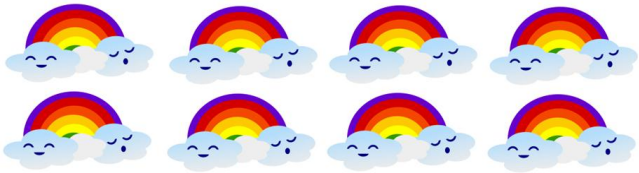

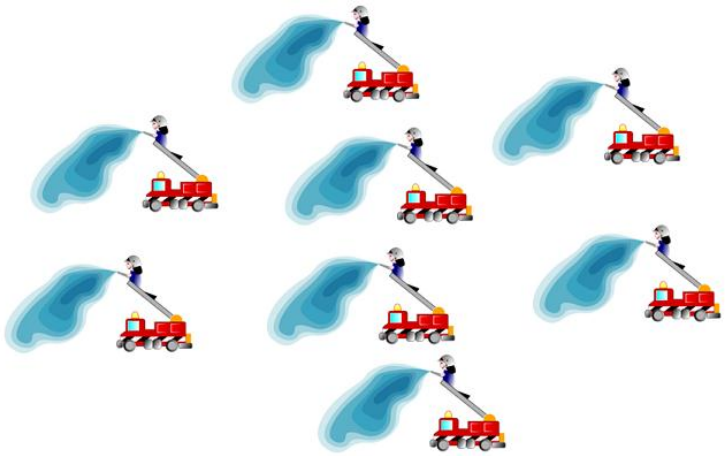

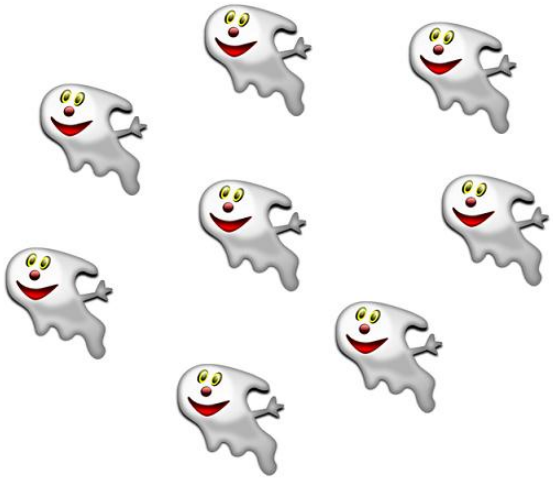

- Count how many objects are in each group and write the answer in the box

8 8 8 8 8

guruparents.com

Nine

Parents, ask your child to:

- Trace the numbers
- Count how many objects are in each group and write the answer in the box

9 9 9 9 9

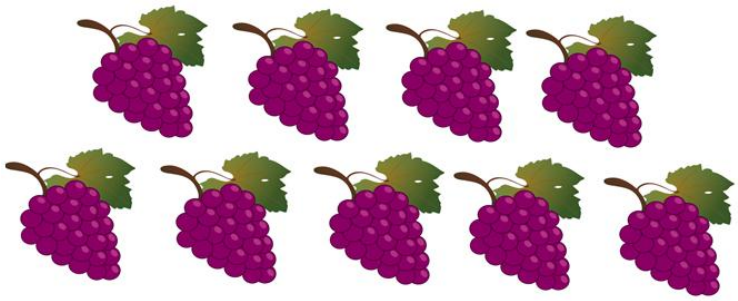

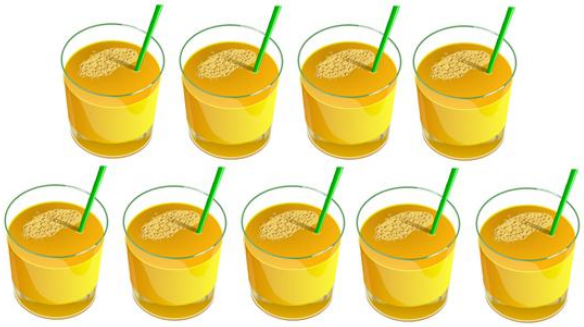

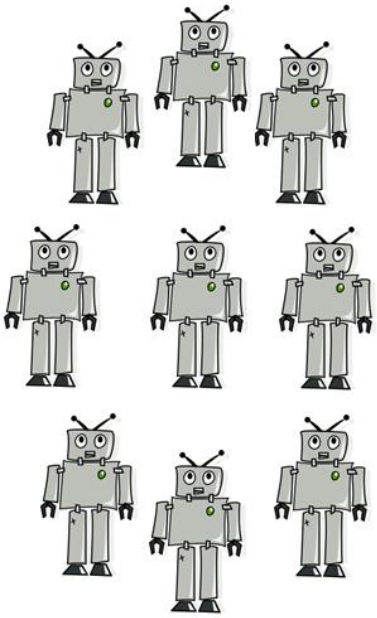

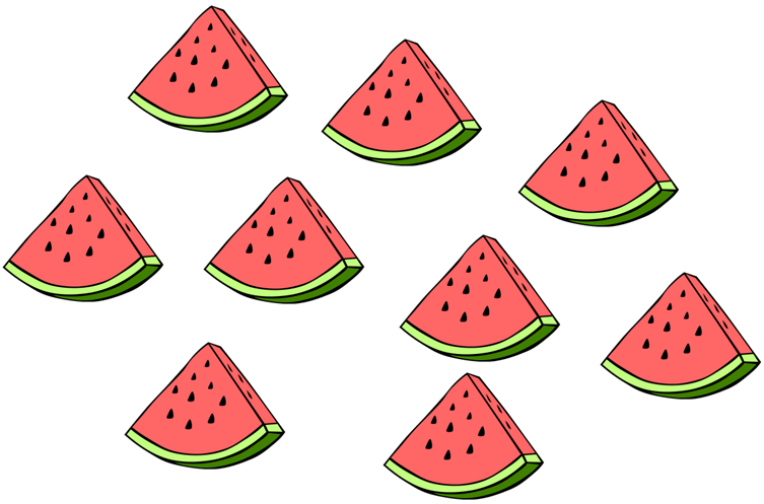

guruparents.com

Ten

Parents, ask your child to:

- Trace the numbers
- Count how many objects are in each group and write the answer in the box

10 10 10 10

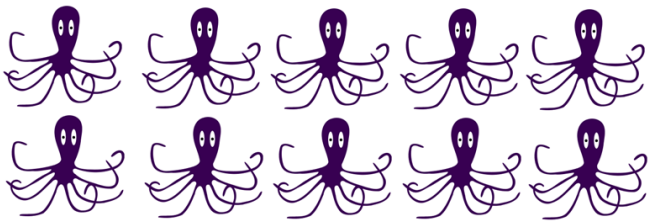

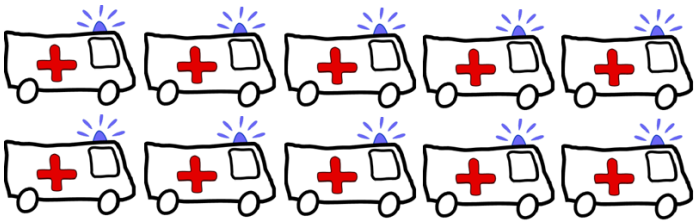

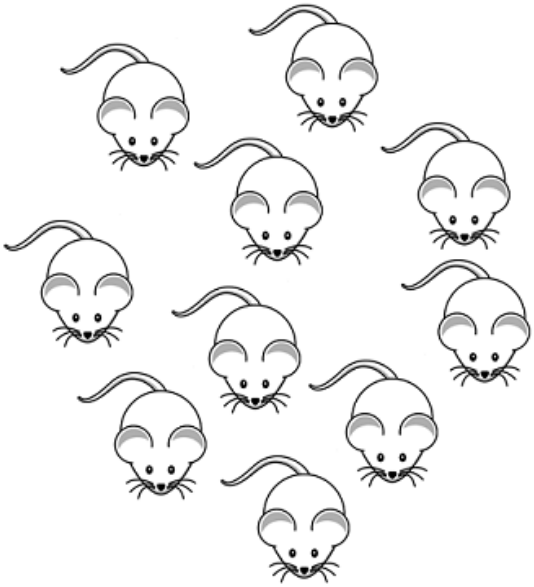

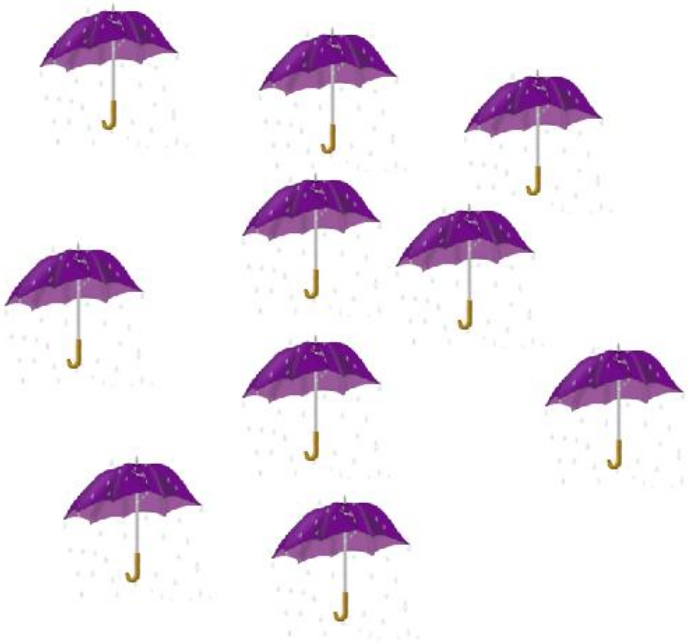

guruparents.com