Coin Worksheet 1

Circle the coins needed to buy each item

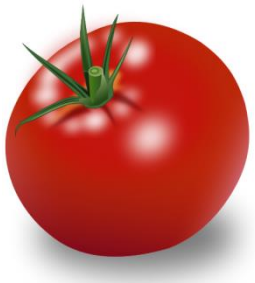

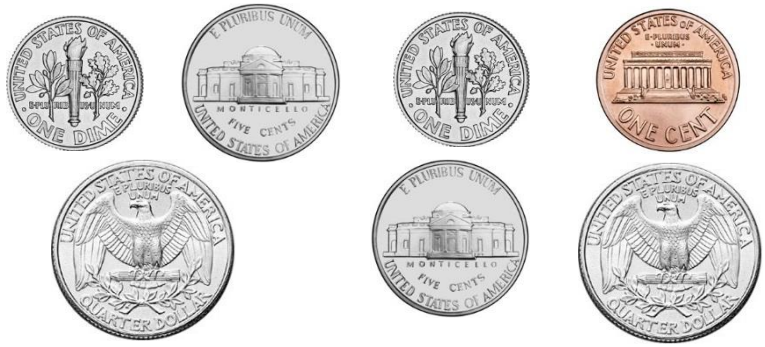

Tomato: 40 cents

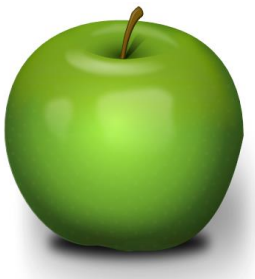

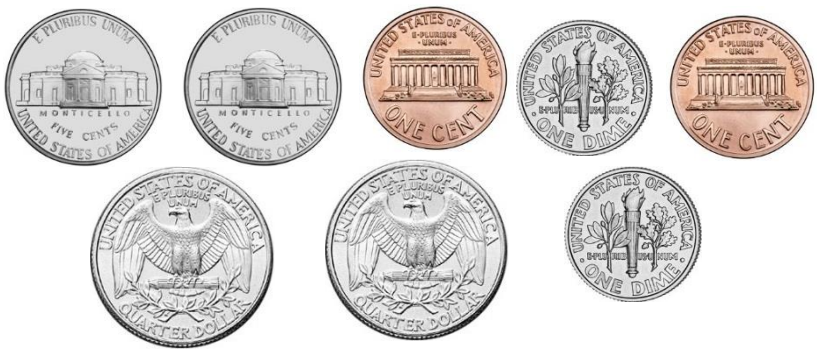

Apple: 50 cents

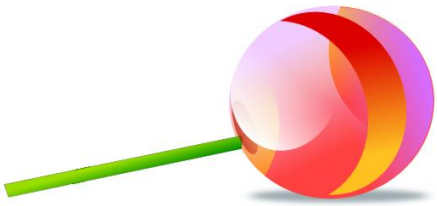

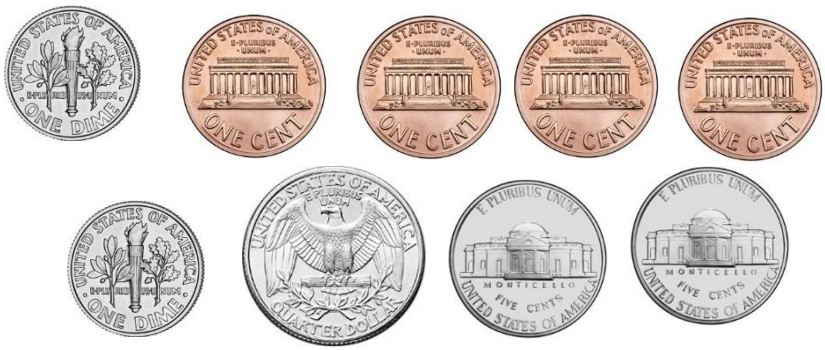

Lollipop: 18 cents

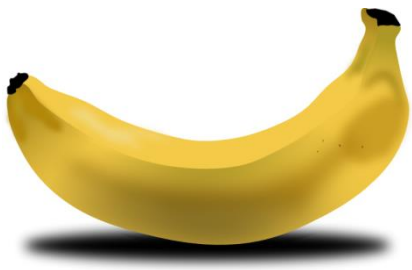

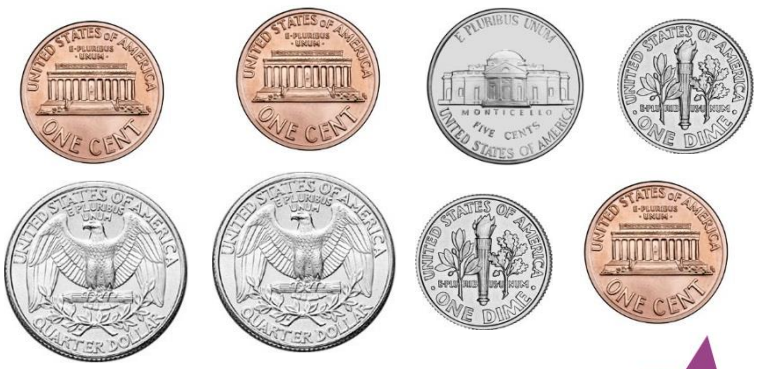

Banana: 36 cents

guruparents.com

Coin Worksheet 2

Circle the coins needed to buy each item

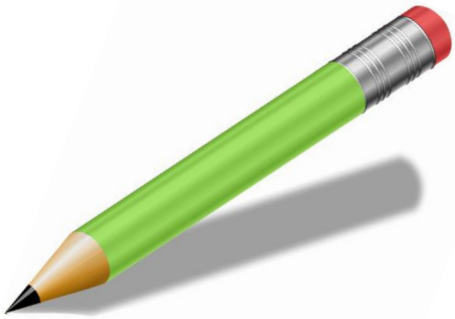

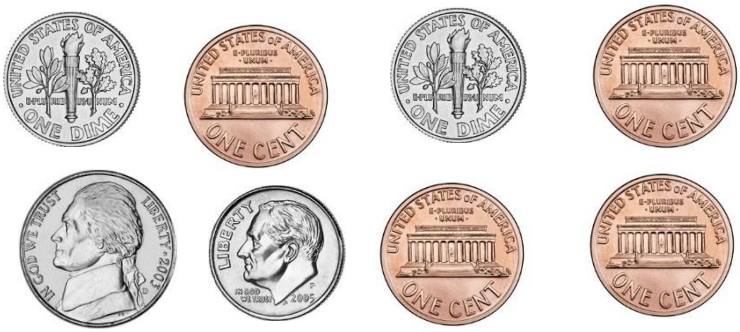

Pencil: 25 cents

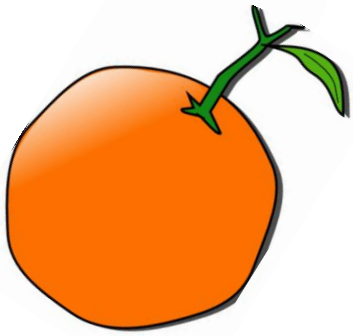

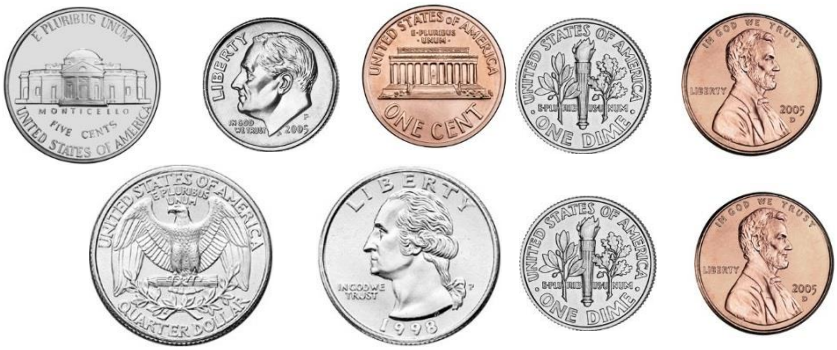

Orange: 47 cents

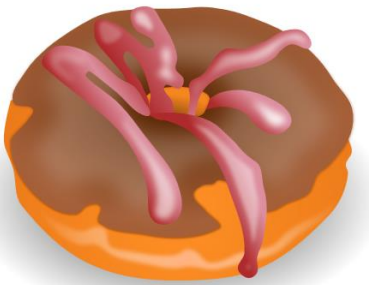

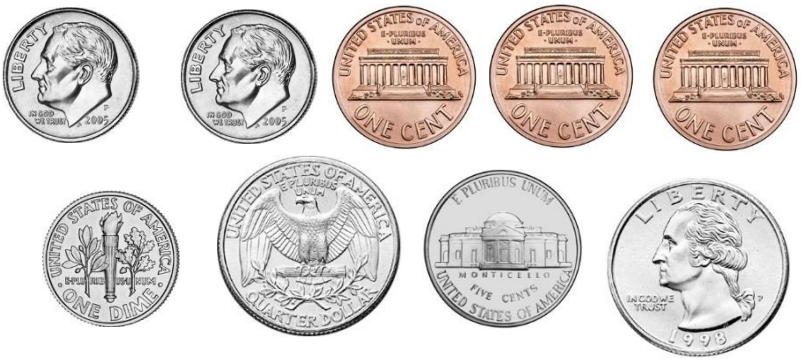

Doughnut: 75 cents

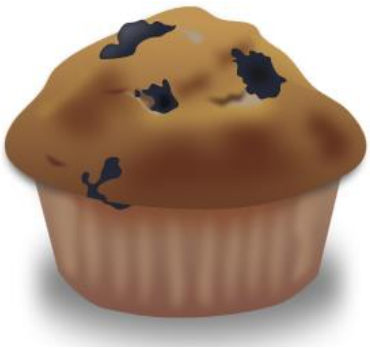

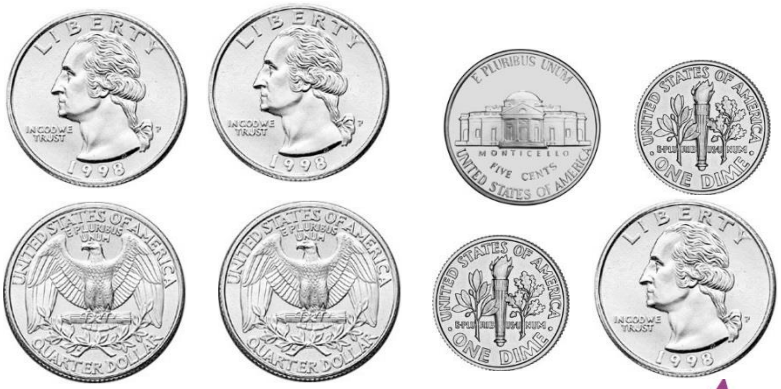

Muffin: $1.20

guruparents.com

Coin Worksheet 3

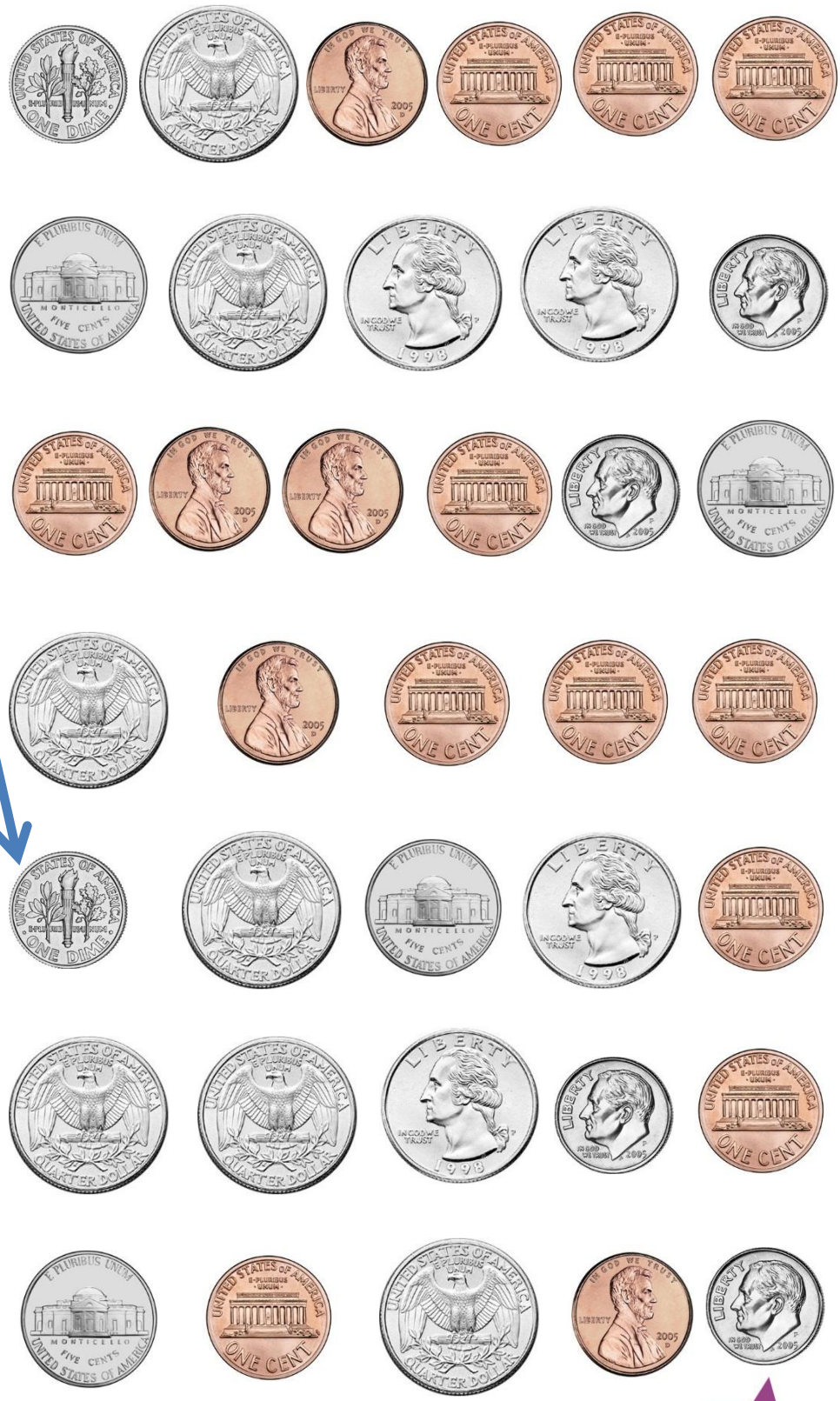

Draw a line from each price to the row containing that amount in coins. The first one has been done for you.

66 cents

42 cents

29 cents

19 cents

86 cents

39 cents

90 cents

guruparents.com

Coin Worksheet 4

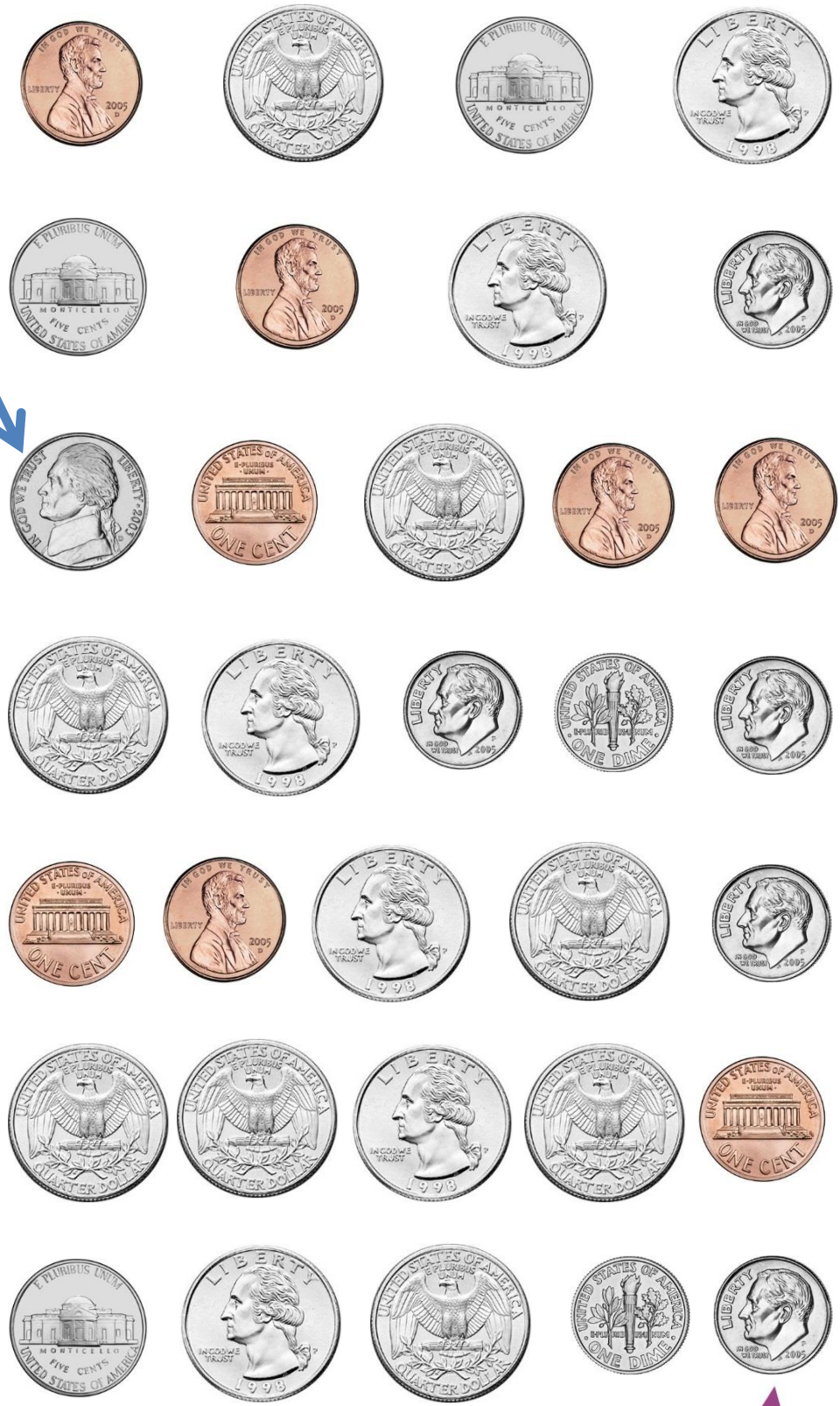

Draw a line from each price to the row containing that amount in coins. The first one has been done for you.

33 cents

75 cents

56 cents

$1.01

80 cents

62 cents

41 cents

guruparents.com

Coin Worksheet 5

Add the coins in each row together and write down their total value. The first one has been done for you.

8 cents

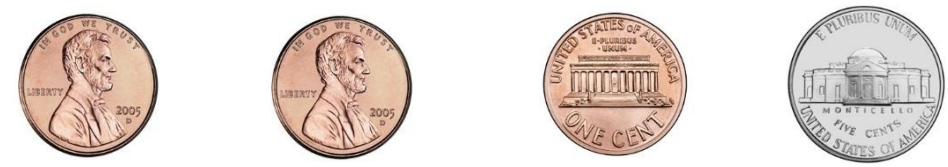

_____

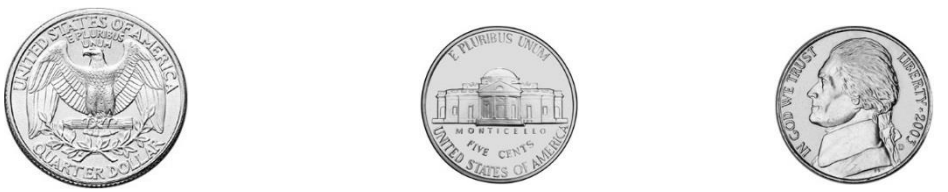

_____

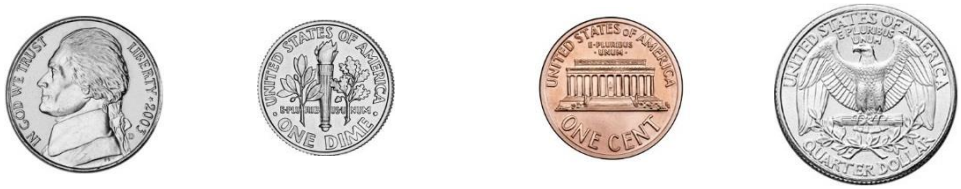

_____

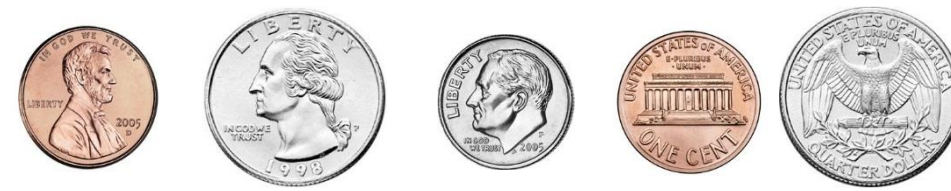

_____

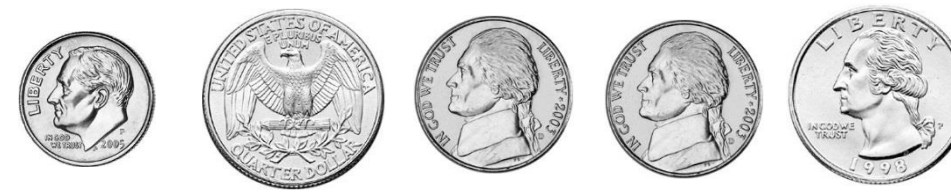

_____

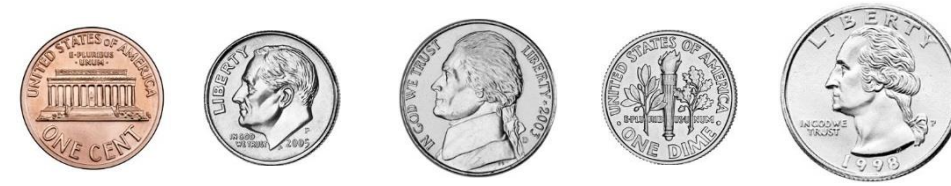

_____

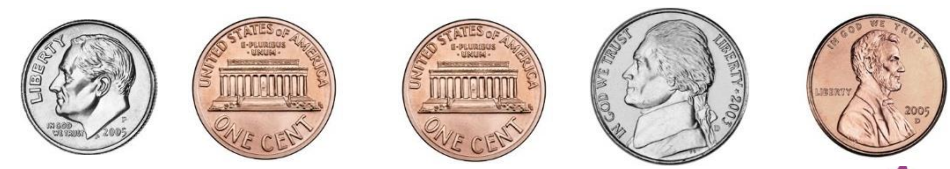

guruparents.com

Coin Worksheet 6

Add the coins in each row together and write down their total value. The first one has been done for you.

43 cents

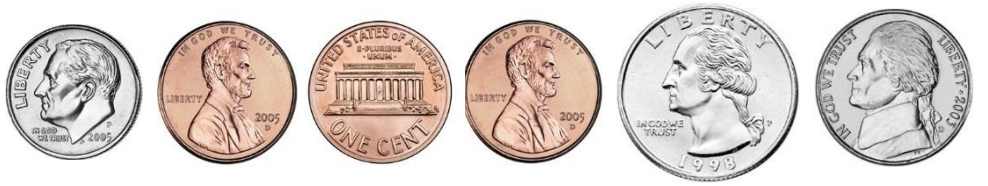

_____

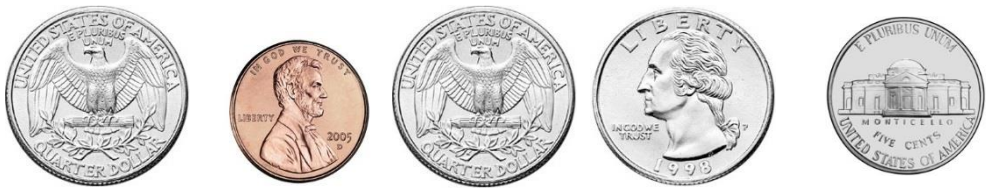

_____

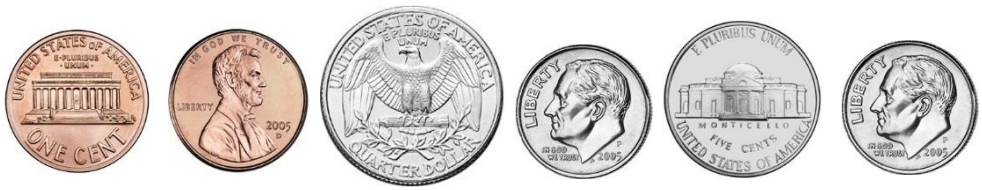

_____

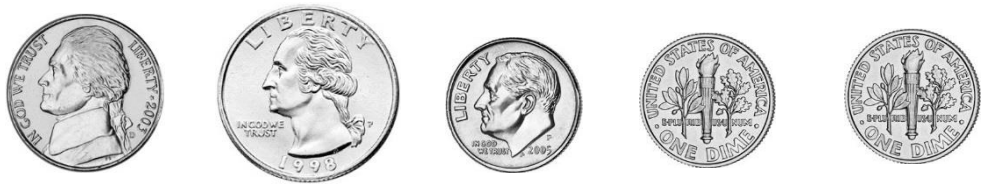

_____

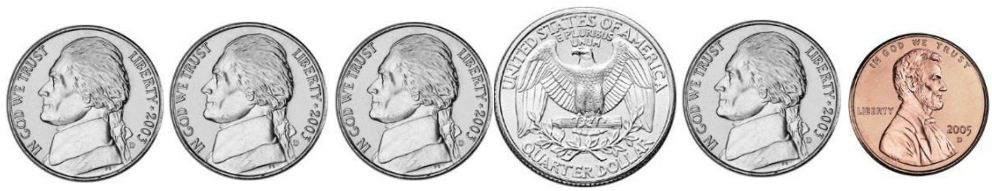

_____

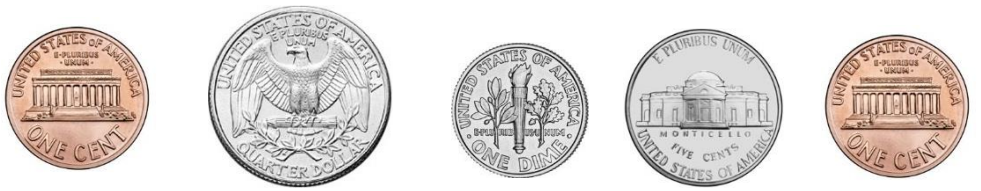

_____

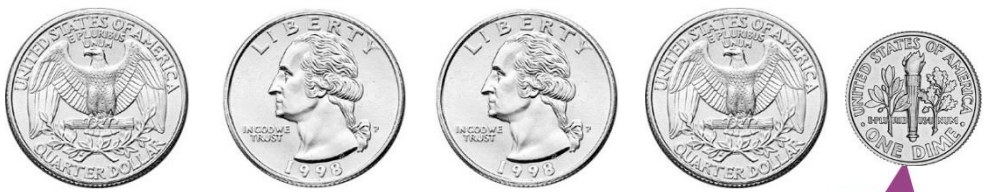

guruparents.com