Coin Worksheet 6

Add the coins in each row together and write down their total value. The first one has been done for you.

43 cents

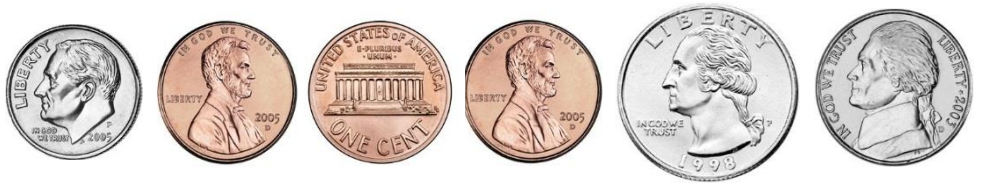

_____

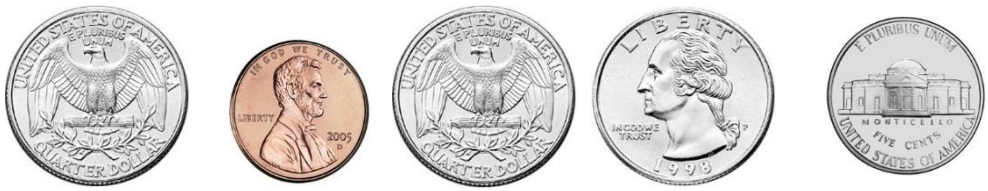

_____

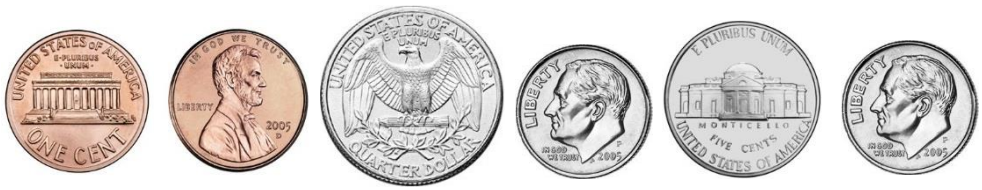

_____

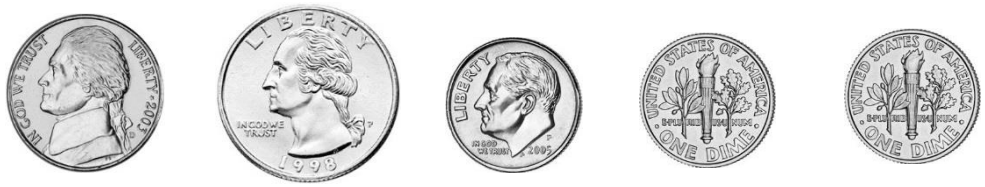

_____

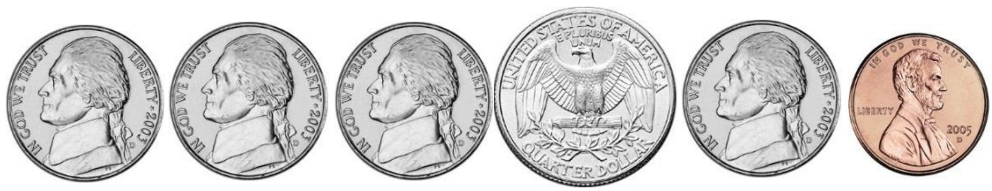

_____

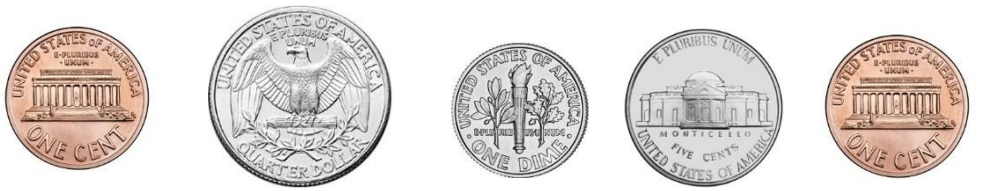

_____

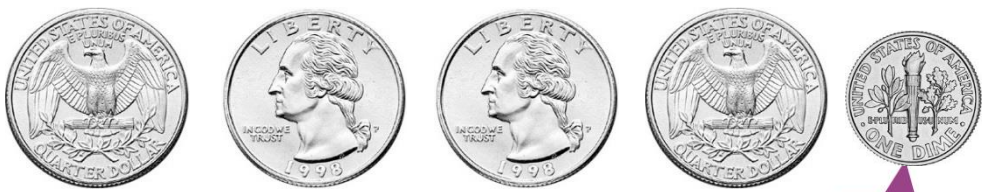

guruparents.com