Christmas Worksheet 9

Parents, help your child to:
1. Count the objects in the first two groups
2. Write the number of objects on the line below each group
3. Add/subtract the two numbers and write it on the line below the third group

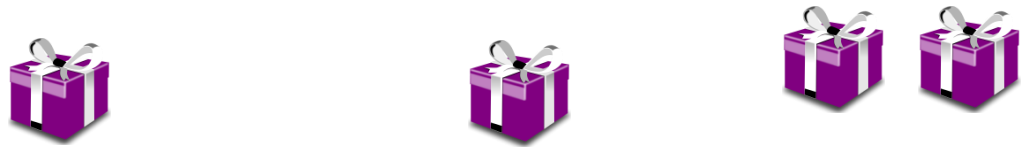

_____ + _____ = _____

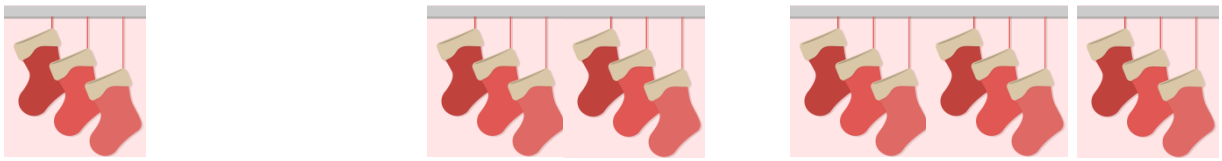

_____ + _____ = _____

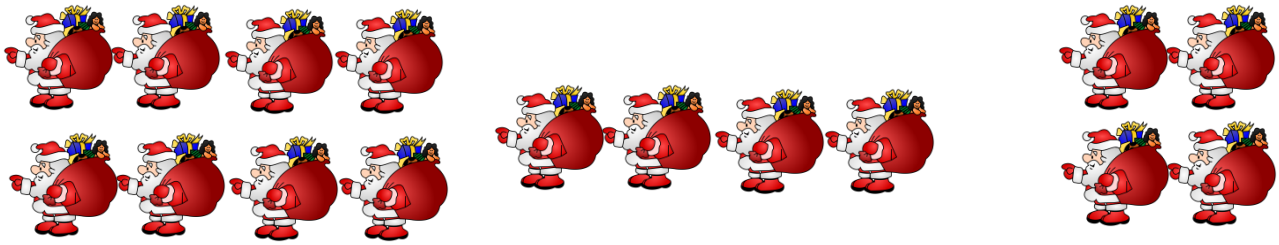

_____ − _____ = _____

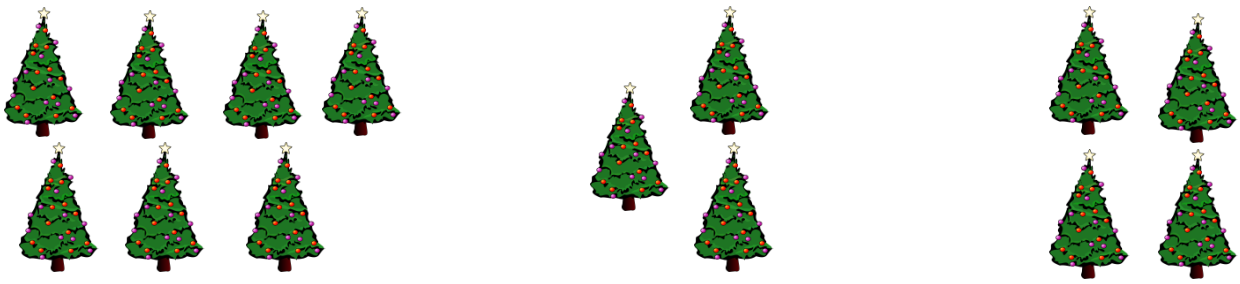

_____ − _____ = _____

guruparents.com

Christmas Worksheet 9

Answers

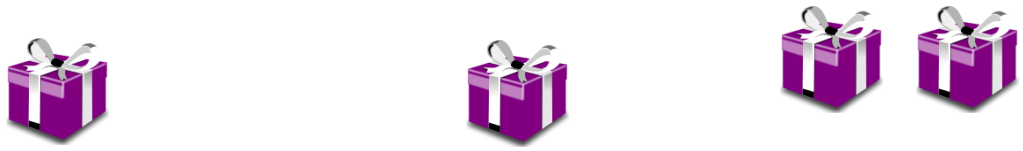

1 + 1 = 2

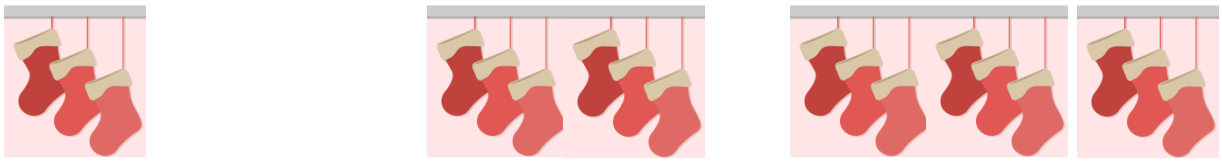

3 + 6 = 9

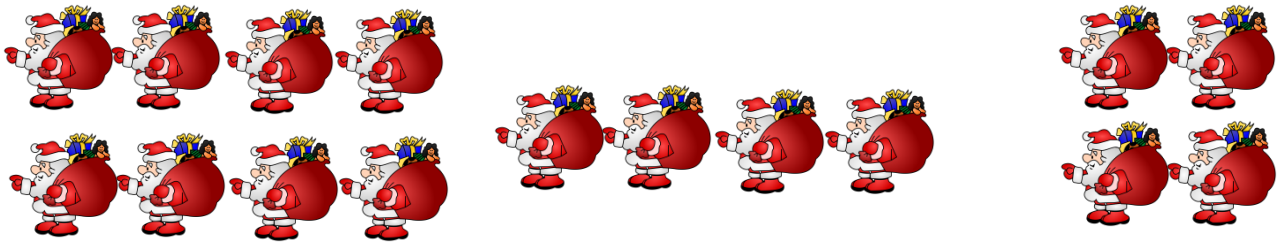

8 − 4 = 4

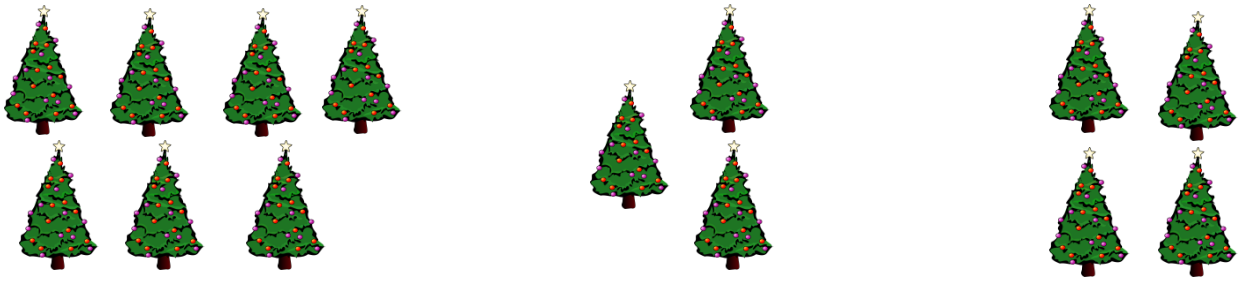

7 − 3 = 4

guruparents.com